COMPARING FRACTIONS WORKSHEET

Fill in the blanks. Write or illustrate fractions, then compare using the symbols on the right.

> < =

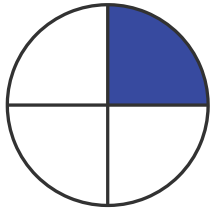

$\frac{1}{4}$

Drag and drop the symbols here.

$\frac{3}{4}$

Illustrate the fraction here.

$\frac{1}{4}$

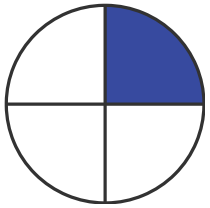

Write the fraction here.

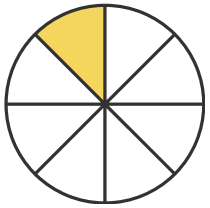

$\frac{9}{5}$

Illustrate the fraction here.

$1\frac{4}{5}$

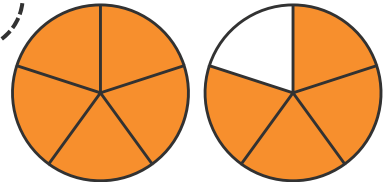

Write the fraction here.

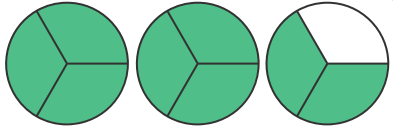

$2\frac{9}{10}$

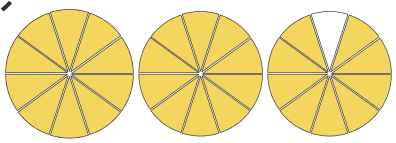

ANSWER KEY

COMPARING FRACTIONS

Fill in the blanks. Write or illustrate fractions, then compare using the symbols on the right.

> < =

$\frac{1}{4}$ < $\frac{3}{4}$

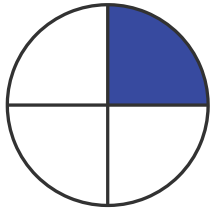

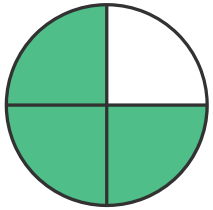

$\frac{1}{4}$ > $\frac{1}{8}$

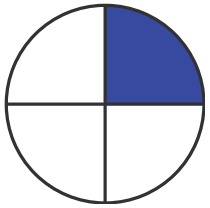

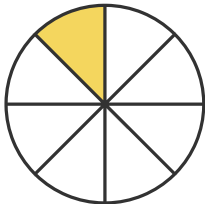

$\frac{9}{5}$ = $1\frac{4}{5}$

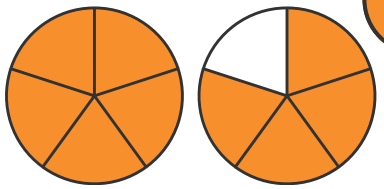

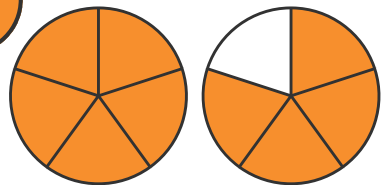

$2\frac{2}{3}$ < $2\frac{9}{10}$

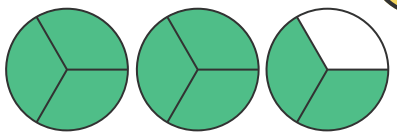

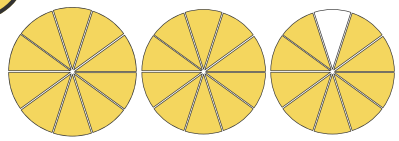

RESOURCE PAGE

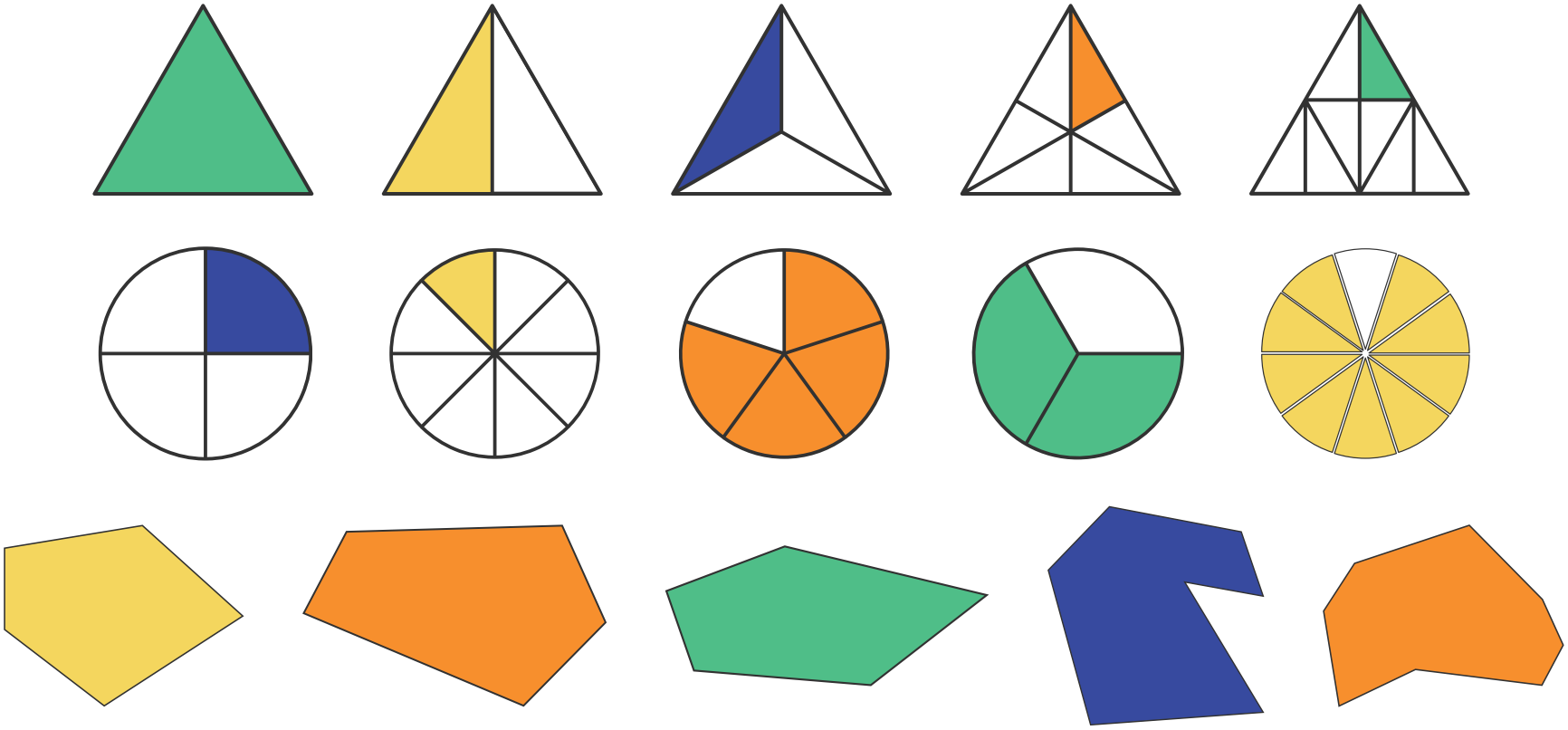